Physics 21 Problem Set 8

Harry Nelson

due Monday, Feb. 28 at 5pm

Course Announcements:
Reading for these Problems: RHK4 14-4 and 14-5, 15-1 through 15-6, KK 10.1.
PSR Fellows, who are advanced Physics Majors, are available to help you in the PSR Wed. & Thurs. from 6-8pm, and Sunday in 1640 Broida, 6-8pm.

1.

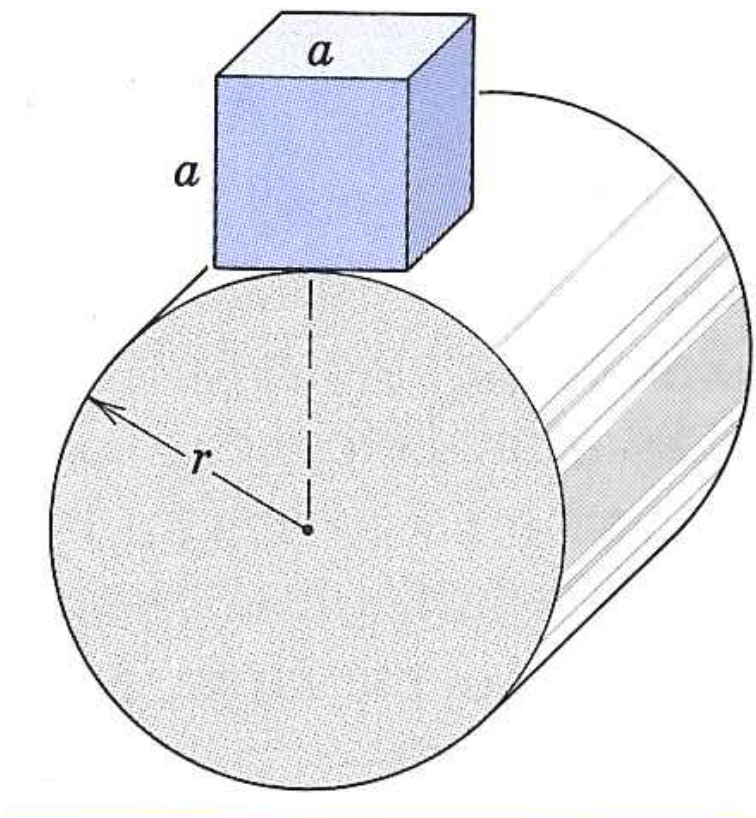

Figure 1: Problem 1.

(RHK4 14.40) A cube of uniform density, mass m, and edge length a is balanced on a cylindrical surface of radius r as shown in Fig. 1. Show that the criterion for stable equilibrium of the cube, assuming that friction is sufficient to prevent slipping, is $r > a/2$. The key to this problem is considering whether the center of mass of the cube increases or decreases in elevation when the cube tilts and moves. A clever diagram gives the answer away, as well as understanding the meaning of the tilt angle θ being in radians.

2.

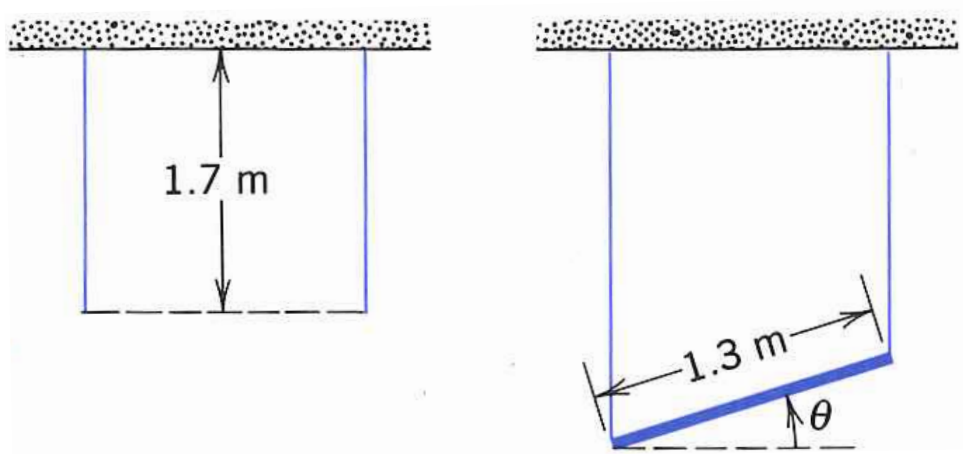

Figure 2: Problem 2.

TABLE 1 SOME ELASTIC PROPERTIES OF SELECTED MATERIALS OF ENGINEERING INTEREST

(RHK4 14.46) A uniform bar of mass $m = 4.7\,\text{kg}$ and length $L = 1.3\,\text{m}$ is suspended at the ends by two vertical wires. Both wires are cylindrical, and one is steel with a diameter of $d_1 = 1.2\,\text{mm}$, while the other is aluminum and has a diameter of $d_2 = 0.84\,\text{mm}$. Before the bar was attached, the wires were of the same 1.7 m length. Find the angle θ between the bar and the horizontal; see Fig 2. You can assume that θ is so small that $\sin\theta = \theta$, as long as θ is in radians. Ignore the change in diameters of the wires; the bar and wires are in the same plane. A table of Young's moduli and other quantities is in Fig. 3.

Material	*Density* (kg/m³)	*Young's Modulus* (10^9 N/m²)	*Ultimate Strength* (10^6 N/m²)	*Yield Strength* (10^6 N/m²)
Steel[a]	7860	200	400	250
Aluminum	2710	70	110	95
Glass	2190	65	50[b]	—
Concrete[c]	2320	30	40[b]	—
Wood[d]	525	13	50[b]	—
Bone	1900	9[b]	170[b]	—
Polystyrene	1050	3	48	—

[a] Structural steel (ASTM-A36).
[b] In compression.
[c] High strength.
[d] Douglas fir.

Figure 3: Problem 2.

3. (RHK4 15.8) A body oscillates with simple harmonic motion according to the equation:

$$x(t) = (6.12\,\text{m})\cos[(8.38\,\text{rad/s})t + 1.92\,\text{rad}].$$

Find, numerically,

(a) the displacement as a function of time, and at the specific time $t = 1.90\,\text{s}$;

(b) the velocity as a function of time, and at the specific time $t = 1.90\,\mathrm{s}$;

(c) the acceleration as a function of time, and at the specific time $t = 1.90\,\mathrm{s}$;

(d) the frequency (*not* circular frequency); and

(e) the period of the motion.

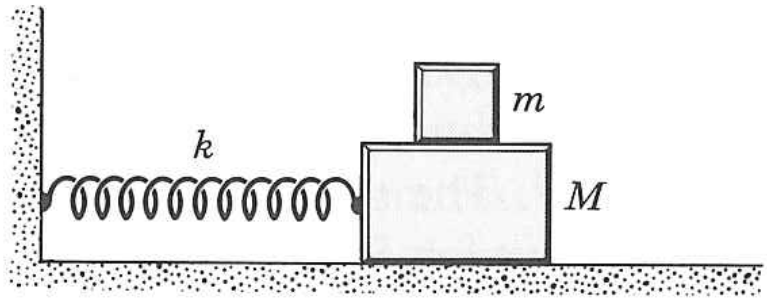

Figure 4: Problem 4.

4. (RHK4 15.14) Two blocks ($m = 1.22\,\mathrm{kg}$ and $M = 8.73\,\mathrm{kg}$) and a spring ($k = 344\,\mathrm{N/m}$) are arranged on a horizontal, frictionless surface as shown in Fig. 4. The coefficient of static friction between the blocks is $\mu_s = 0.42$. Find the maximum possible amplitude of the simple harmonic motion if no slippage is to occur between the blocks.

5. (RHK4 15.30) A $5.13\,\mathrm{kg}$ object moves on a horizontal frictionless surface under the influence of spring with force constant $k = 9.88\,\mathrm{N/cm}$. The object is displaced from equilibrium $x(0) = 53.5\,\mathrm{cm}$ and given an initial velocity of $v(0) = 11.2\,\mathrm{m/s}$ gack toward the equilibrium position. Find

   (a) the frequency of the motion,

   (b) the initial potential energy $U(0)$ of the system,

   (c) the initial kinetic energy $K(0)$ of the system,

   (d) the amplitude of the motion, and

   (e) make a plot of energy versus displacement from equilbrium, showing $U(x)$, $U(0)$, $K(0)$, the total energy, and the turning points.

6. Make a table with 6 columns, where the first column is the angle θ in radians, and make the 12 entries in the first column $\theta = 0.001, 0.002, 0.005, 0.01, 0.02, 0.05, 0.1, 0.2, 0.5, 0.75, 1, 1.1$ radians. Then make the second column $\sin\theta$, and evaluate it for 12 θ values given. Make the third column the percentage difference between θ and $\sin\theta$, that is, $100 \times (\theta - \sin\theta)/\sin\theta$. The last three columns make $(1 - \cos\theta)$, $\theta^2/2$, and percentage difference between $\theta^2/2$ and $1 - \cos\theta$. In the each case, at what given value of θ is the percentage difference closest to 10%?

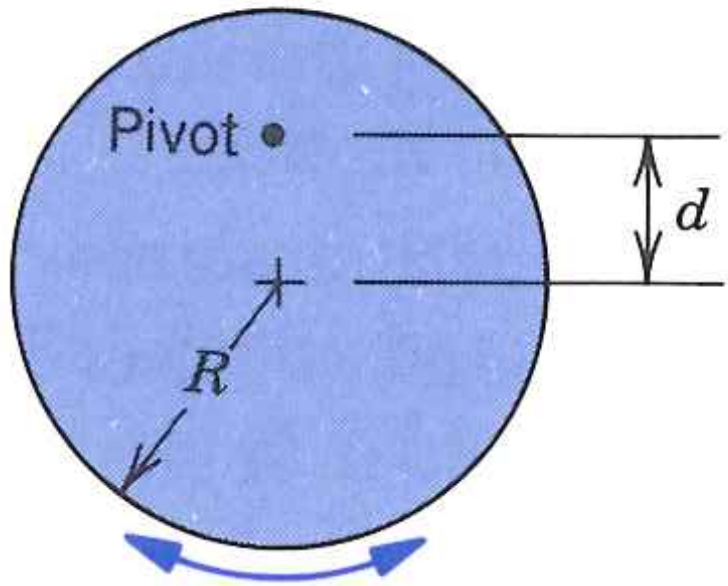

Figure 5: Problem 7.

7. (RHK4 15.45) A physical pendulum consists of a uniform solid disk of mass $M = 563\,\mathrm{g}$ and a radius $R = 14.4\,\mathrm{cm}$ supported in a vertical plane by a pivot located a distance $d = 10.2\,\mathrm{cm}$ from the center of the disk, as shown in Fig. 5. The disk is displaced by a small angle and released. Find the period of the resulting simple harmonic motion.

8. (RHK4 15.49) A pendulum is formed by pivoting a long thin uniform rod of length L and mass m about a point on the rod which is a distance d above the center of the rod.

   (a) Evaluate the small-amplitude period of this pendulum in terms of d, L, m, and g.

   (b) Show that the period has a *minimum* value when $d = L/\sqrt{12} \approx 0.289L$.